8 Metric Measures

Q1. Estimate the lengths of the following and tick the correct option:

a. 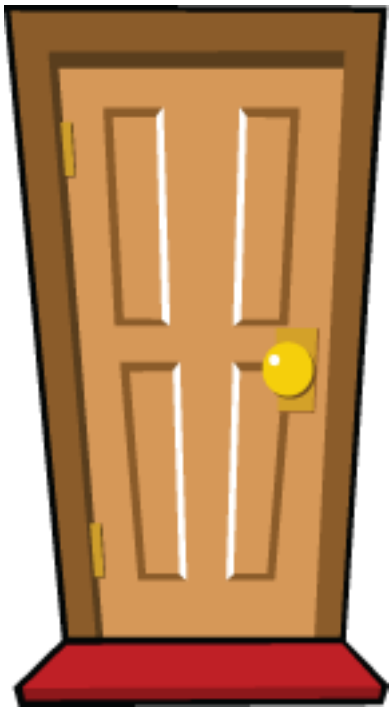 : 115 cm / 115 m

b. 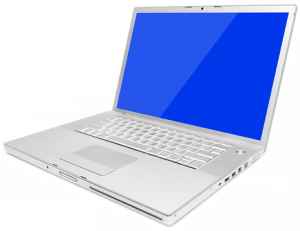 : 31 cm / 31 m

c. 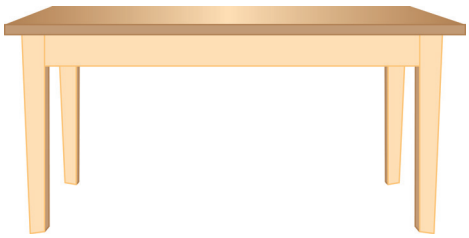 : 200 m / 200 cm

Q2. Find whether the following should be measured in m/cm:

a. Height of a tree — _____

b. Width of your mathematics book — _____

c. Length of your room — _____

Copyright © 2017 Macmillan Publishers India Private Limited. All rights reserved.

Q3. Convert into centimetres:

Length in m and cm	Length in cm
1 m 25 cm	_____
2 m 25 cm	_____
7 m 5 cm	_____

Q4. Following are the lengths of the skipping ropes of 3 girls. Whose skipping rope is the longest?

Name	Length of the skipping rope
Anu	1m 35 cm
Shipra	1 m 97 cm
Smita	98 cm

Answer: _____

Q5. Observe the height of the lamps given below. Match the lamps with their heights:

a.

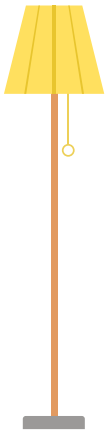

b.

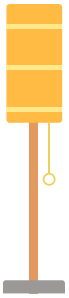

c.

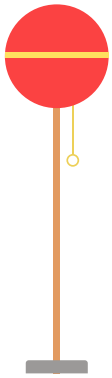

2 m 5 cm | 2 m 50 cm | 1 m 95 cm

Q6. Fill in the blanks with heavier or lighter:

a. A newspaper is _____ than a tissue paper.

b. A feather is _____than a book.

c. A chair is _____ than a pillow.

Copyright © 2017 Macmillan Publishers India Private Limited. All rights reserved.

Q7. Look at the following weighing balance and write the weights:

a.

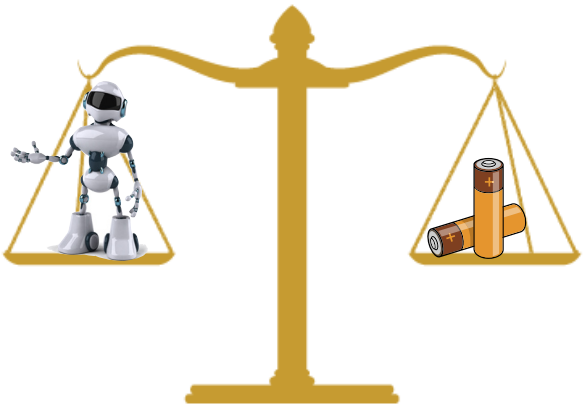

Weight of a robot = _____ cells

b.

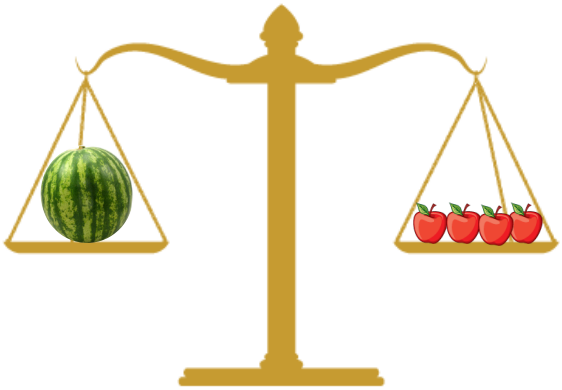

Weight of a watermelon= _____ apples

Q8.

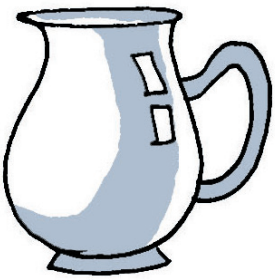

Draw an object that has lesser capacity than the given object:

Q9.

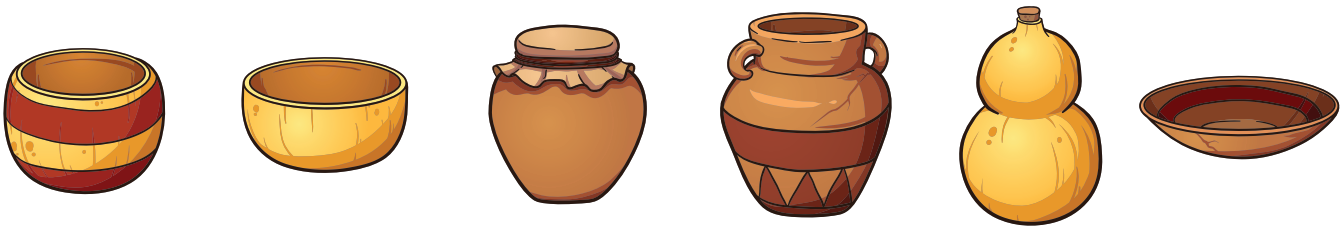

Out of the following containers circle the one with the least capacity:

Copyright © 2017 Macmillan Publishers India Private Limited. All rights reserved.

Q10. Arrange the following items from shortest to longest:

Bed, pencil box, eraser, ruler, desk

_____, _____, _____, _____, _____

Q11. Compare the weights of the following and put the correct sign <, > or =.

a. Weight of a gold ring ____ Weight of a banana

b. Weight of a packet of biscuits ____ Weight of a toothbrush

Q12. Fill in the blanks:

a. 503 cm = 5 m + ____ cm

b. 7 m 23 cm = ____ cm

c. 189 cm = ____ m + 89 cm

Q13.

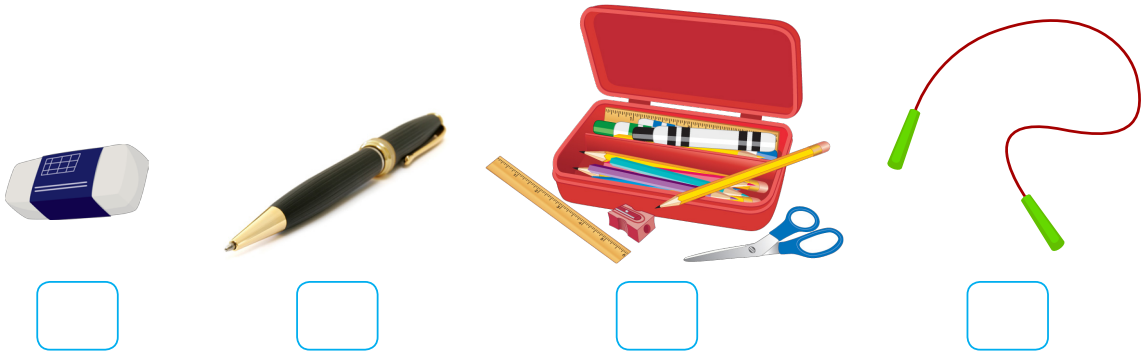

Number the objects (1 to 4) in the increasing order of their length.

Q14. Rajan's height is 143 cm and Mohan's height is 178 cm. Express the height of the taller boy in metres and centimetres.

Answer : ___ m ___ cm

Q15.

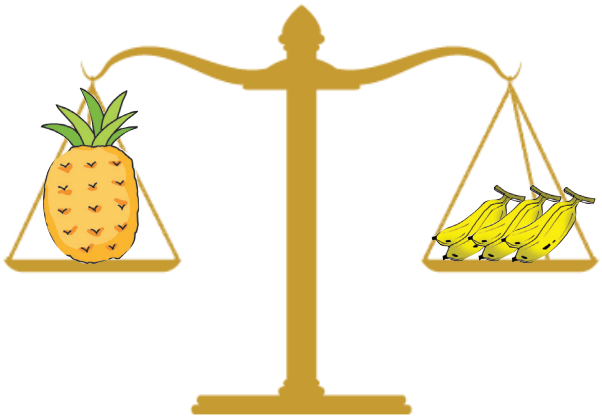

Based on the following picture , answer the question given below:

Which is heavier, a pineapple or 2 bananas?

Answer: _____ is heavier.

Copyright © 2017 Macmillan Publishers India Private Limited. All rights reserved.

ANSWERS

1. a. 115 cm b. 31 cm c. 200 cm
2. a. m b. cm c. m
3.

Length in m and cm	Length in cm
1 m 25 cm	125 cm
2 m 25 cm	225 cm
7 m 5 cm	705 cm

4. Shipra
5. a. b. c.

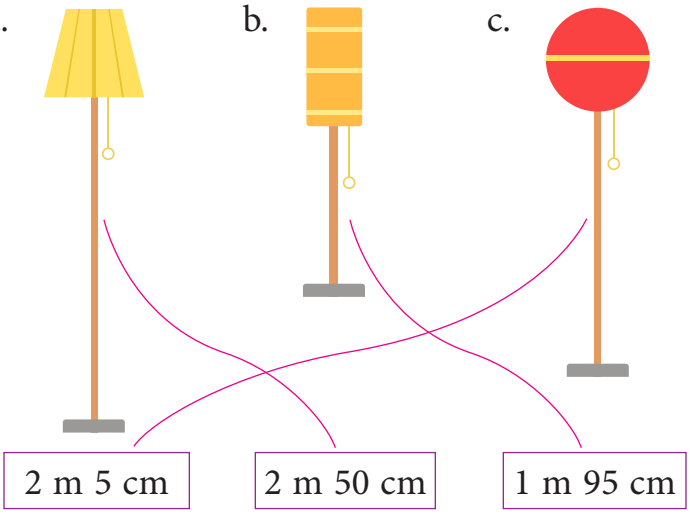

6. a. heavier b. lighter c. heavier
7. a. 2 cells b. 4 apples
8. Draw a small glass or any other object with smaller capacity
9. Last object
10. Eraser, ruler, pencil box, desk, bed
11. a. < b. >
12. a. 3cm b. 723 cm c. 1m
13. 1, 2, 3, 4
14. 1 m 78 cm
15. Pineapple

Copyright © 2017 Macmillan Publishers India Private Limited. All rights reserved.